Comparing Three-Digit Numbers

Part 1: Write <, >, or = on each line.

a. 234 _____ 432 **b.** 768 _____ 786 **c.** 967 _____ 697

d. 55 _____ 231 **e.** 712 _____ 721 **f.** 866 _____ 866

g. 337 _____ 373 **h.** 544 _____ 454 **i.** 765 _____ 99

j. 121 _____ 45 **k.** 511 _____ 511 **l.** 113 _____ 131

Part 2: On each line, write out the words, "is greater than," "is less than," or "is equal to."

m. 45 _____ 300

n. 252 _____ 162

o. 989 _

p. 515 _

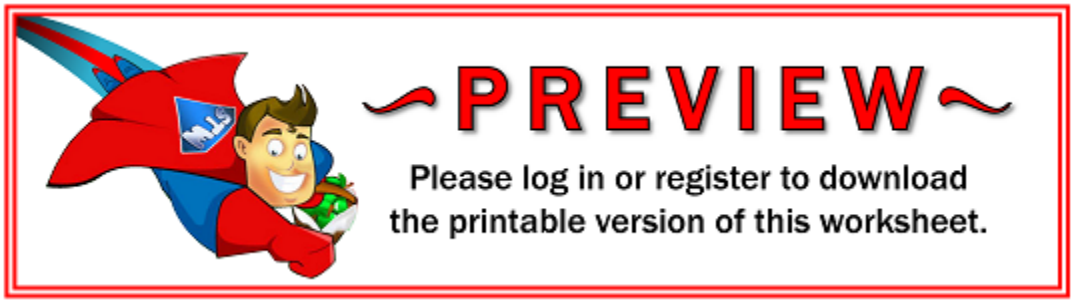

q. 234 _

Part 3: Circle the greater number in each pair.

r. 678, 234 **s.** 407, 470 **t.** 890, 980 **u.** 333, 322

Part 4: Read and answer the questions.

v. Jan and her sister Cindy went bowling. Jan bowled a score of 161. Cindy bowled a 158. Who got the higher score? _____

w. John the carpenter earned 637 dollars in January. He earned 643 dollars in February. In which month did he earn more money? _____

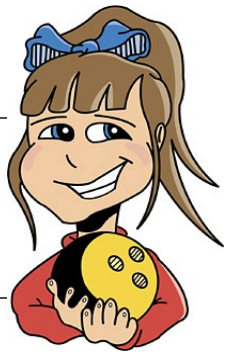

x. Leah has 353 jellybeans in a jar. Grant has 335 jellybeans in a bag. Who has fewer jellybeans? _____

Comparing Three-Digit Numbers - ANSWER KEY

Part 1: Write <, >, or = on each line.

a. 234 < 432	**b.** 768 < 786	**c.** 967 > 697
d. 55 < 231	**e.** 712 < 721	**f.** 866 = 866
g. 337 < 373	**h.** 544 > 454	**i.** 765 > 99
j. 121 > 45	**k.** 511 = 511	**l.** 113 < 131

Part 2: On each line, write out the words, "is greater than," "is less than," or "is equal to."

m. 45 is less than 300

n. 252 is greater than 162

o. 989 i

p. 515 i

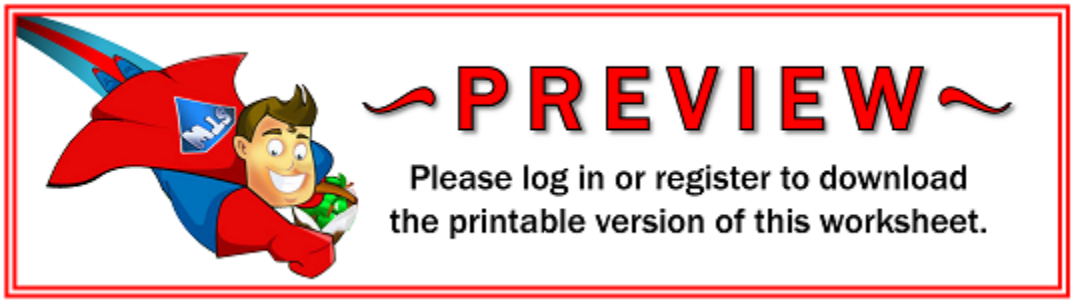

q. 234 i

Part 3: Circle the greater number in each pair.

r. 678, 234	**s.** 407, 470	**t.** 890, 980	**u.** 333, 322

Part 4: Read and answer the questions.

v. Jan and her sister Cindy went bowling. Jan bowled a score of 161. Cindy bowled a 158. Who got the higher score? Jan

w. John the carpenter earned 637 dollars in January. He earned 643 dollars in February. In which month did he earn more money? February

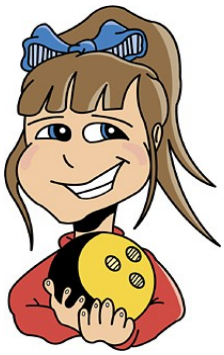

x. Leah has 353 jellybeans in a jar. Grant has 335 jellybeans in a bag. Who has fewer jellybeans? Grant